Year 4 Mrs Kitching's Group Arithmetic Homework 7 Complete by 11/11/2020

1	10 – 2 =
2	13 + 2 + 8 =
3	81 – 2 =
4	7 x 2 =
5	80 + 20 =
6	24 + 22 =

7	4 x 5 =	
8	12 + 3 =	
9	6 + 4 + 2 =	
10	☐ + 30 = 100	
11	50 - 30 =	
12	40 - 7 =	

13	Order the following numbers from smallest to largest 42 61 98 54 76 9
14	Write the value of '5' in the following numbers. **15** **52**
15	Complete the table: <table><tr><th>Number</th><th>Tens</th><th>Ones</th></tr><tr><td>15</td><td>1 ten</td><td>5 ones</td></tr><tr><td>05</td><td></td><td></td></tr><tr><td>36</td><td></td><td></td></tr><tr><td>74</td><td></td><td></td></tr></table>
16	Fill in the gaps. 86 is _____ tens and _____ones _____ + _____ = 86
17	Use the correct symbol <, > or = 46 ☐ 48 39 ☐ 49 13 ☐ 53 ☐ 25
19	Name the shape and complete the properties table: 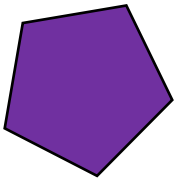 <table><tr><td>Name of shape</td><td></td></tr><tr><td>Number of sides</td><td></td></tr><tr><td>Number of faces</td><td></td></tr><tr><td>Number of vertices</td><td></td></tr></table>
20	Draw a pair of parallel lines